Name RELEASED FORM

Geometry

Form H

H

North Carolina Test of Geometry

Public Schools of North Carolina
www.ncpublicschools.org
State Board of Education
Department of Public Instruction
Division of Accountability Services/North Carolina Testing Program
Raleigh, North Carolina 27699-6314

© 2009 *All rights reserved. This document may not be reproduced by any means, in whole or in part, without prior written permission from the North Carolina Department of Public Instruction, Raleigh, North Carolina.*

1. What is the ***approximate*** area of a 70° sector of a circle with a radius of 8 inches?

A 5 in.^{2}

B 10 in.^{2}

C 39 in.^{2}

D 156 in.^{2}

2. $\overline{JK}$ and $\overline{LM}$ are perpendicular diameters of a circle. They are each 12 inches long. What is the ***approximate*** length of chord $\overline{LK}$?

A 17 in.

B 12 in.

C 10.4 in.

D 8.5 in.

3.

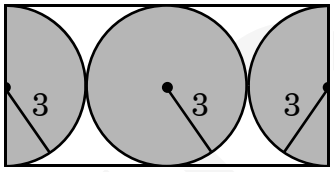

A rectangle contains two inscribed semicircles and a full circle, as shown below.

If a point is chosen at random inside the rectangle, what is the ***approximate*** probability that the point will also be inside the shaded region?

A 85%

B 79%

C 75%

D 50%

4. The midpoint of $\overline{PQ}$ is R. R has coordinates $(^-3, 2, ^-1)$ and P has coordinates $(4, ^-6, ^-6)$. What are the coordinates of Q?

A $(^-10, 10, 4)$

B $(^-3.5, 4, 2.5)$

C $(0.5, ^-2, ^-3.5)$

D $(11, ^-14, ^-11)$

RELEASED

5. A cone has a radius of 12 cm and a height of 9 cm. What is the ***approximate*** lateral surface area of the cone? (To calculate the lateral surface area, A, use the formula $A = \pi rl$, where r is the radius and l is the slant height.)

A 89 cm^2

B 123 cm^2

C 424 cm^2

D 565 cm^2

6. A garden has the shape of an isosceles right triangle. The length of the hypotenuse is 24 feet. What is the area of the garden?

A 576 ft^2

B 288 ft^2

C 203 ft^2

D 144 ft^2

RELEASED

7.

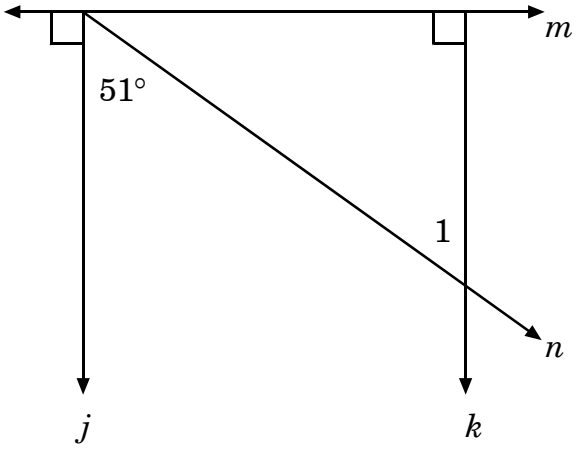

In the diagram below, $j \perp m$ and $k \perp m$.

What is $m\angle 1$?

A 39

B 47

C 51

D 129

8. Which pattern would fold to make a pyramid with a square base?

A

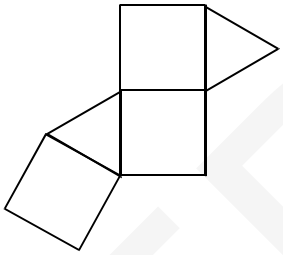

B

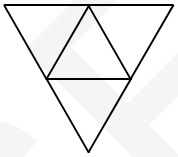

C

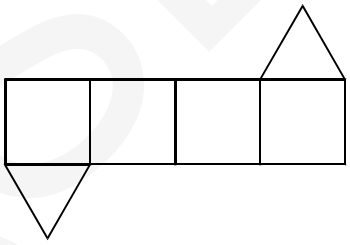

D

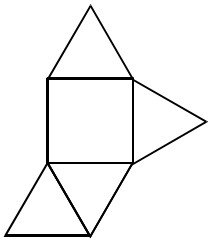

RELEASED

9.

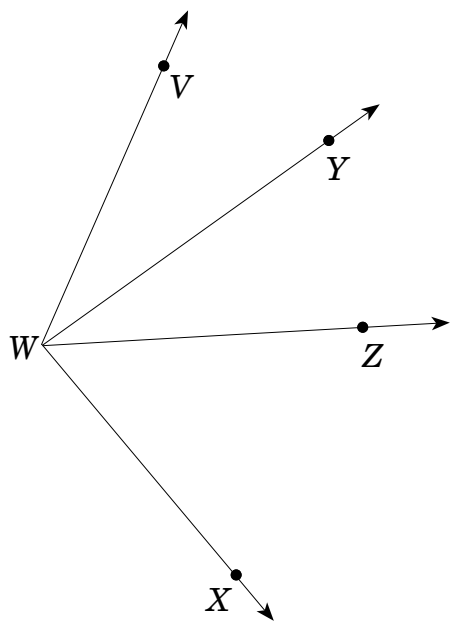

In the figure below, $\overrightarrow{WY}$ bisects $\angle VWZ$, $m\angle VWY = 32$, and $m\angle VWX = 117$.

What is $m\angle ZWX$?

A 85

B 53

C 42.5

D 26.5

10. ▱$WXYZ$ is a parallelogram. If $m\angle W = 40$, what is $m\angle Z$?

A 40

B 50

C 140

D 150

11.

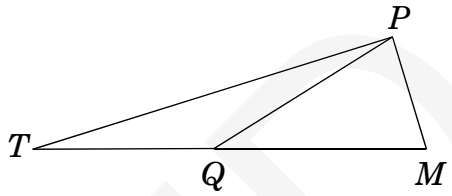

In the diagram below, $\overline{PQ} \cong \overline{MQ}$ and $m\angle M = 70$.

What is $m\angle TQP$?

A 70

B 110

C 140

D 150

12. What is the measure of an interior angle of a regular polygon with 16 sides?

A 22.5°

B 25.7°

C 157.5°

D 205.7°

RELEASED

13. M is the midpoint of $\overline{RS}$, $RM = (3x+1)$, and $MS = (4x-2)$. What is RS?

A 20

B 17

C 10

D 3

14. The slope of a line tangent to a circle is $\frac{2}{5}$. What is the slope of the line that passes through the point of tangency and the center of the circle?

A $\frac{-5}{2}$

B $\frac{-2}{5}$

C $\frac{2}{5}$

D $\frac{5}{2}$

15. Which statement is logically equivalent to the given statement?

If a quadrilateral is a rhombus, then it is a parallelogram.

A If a quadrilateral is a parallelogram, then it is a rhombus.

B If a quadrilateral is not a rhombus, then it is not a parallelogram.

C If a quadrilateral is not a rhombus, then it is a parallelogram.

D If a quadrilateral is not a parallelogram, then it is not a rhombus.

16. A regular tetrahedron is a triangular pyramid. What is the total surface area of a regular tetrahedron with base edges of 7 cm?

A $7\sqrt{3}$ cm^2

B $14\sqrt{3}$ cm^2

C $28\sqrt{3}$ cm^2

D $49\sqrt{3}$ cm^2

RELEASED

17. A translation is applied to $\triangle FGH$, forming $\triangle F'G'H'$. If the translation is described by $(x', y') = (x + 2, y - 3)$, which graph shows the translation correctly?

A

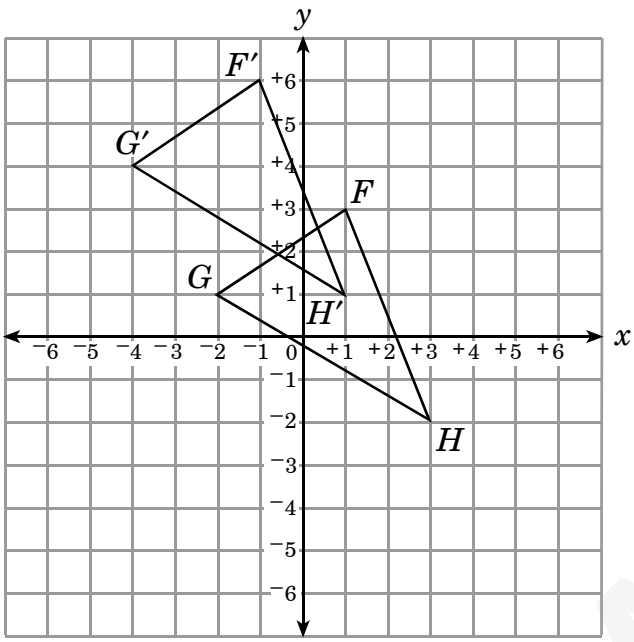

B

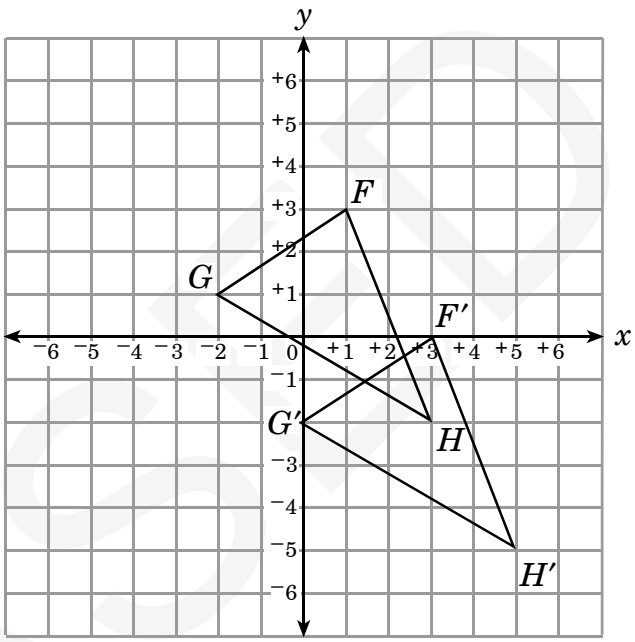

C

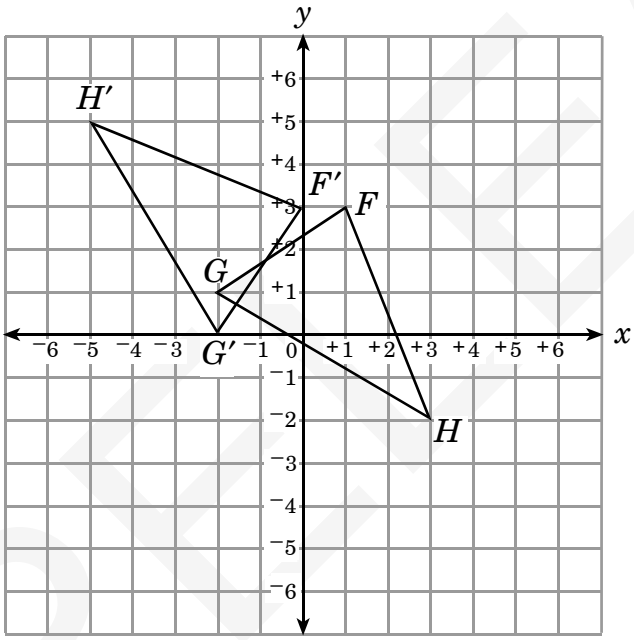

D

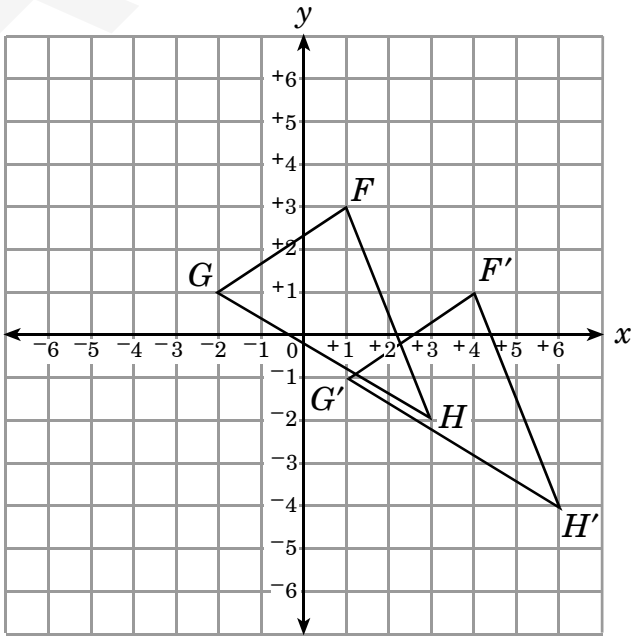

RELEASED

18.

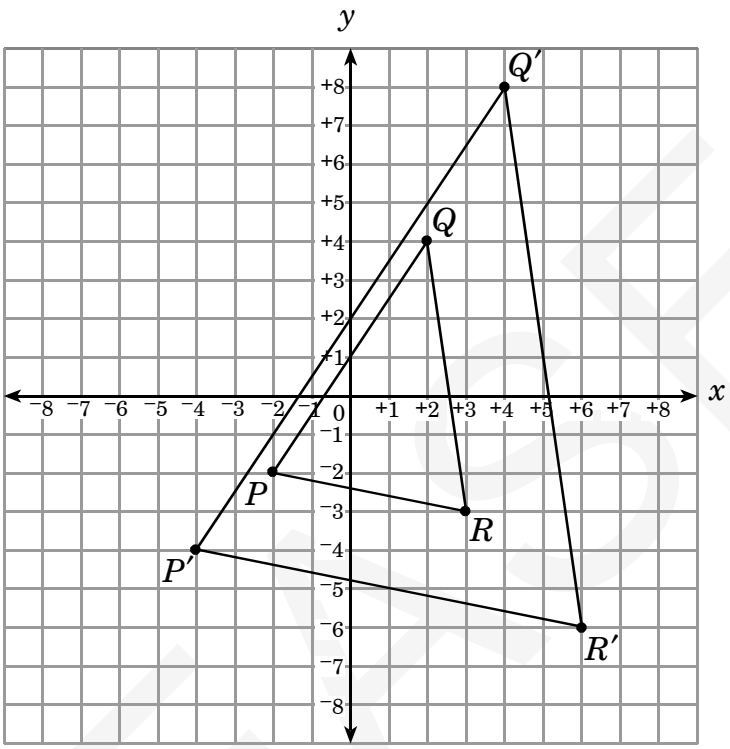

The vertex matrix for $\triangle PQR$ is $\begin{bmatrix} -2 & 2 & 3 \\ -2 & 4 & -3 \end{bmatrix}$. The graph below shows $\triangle PQR$ and its image, $\triangle P'Q'R'$, after a transformation.

Which matrix expression produces the vertex matrix for $\triangle P'Q'R'$?

A $\frac{1}{2}\begin{bmatrix} -2 & 2 & 3 \\ -2 & 4 & -3 \end{bmatrix}$

B $2\begin{bmatrix} -2 & 2 & 3 \\ -2 & 4 & -3 \end{bmatrix}$

C $\frac{1}{2}\begin{bmatrix} -4 & 4 & 6 \\ -4 & 8 & -6 \end{bmatrix}$

D $2\begin{bmatrix} -4 & 4 & 6 \\ -4 & 8 & -6 \end{bmatrix}$

RELEASED

19.

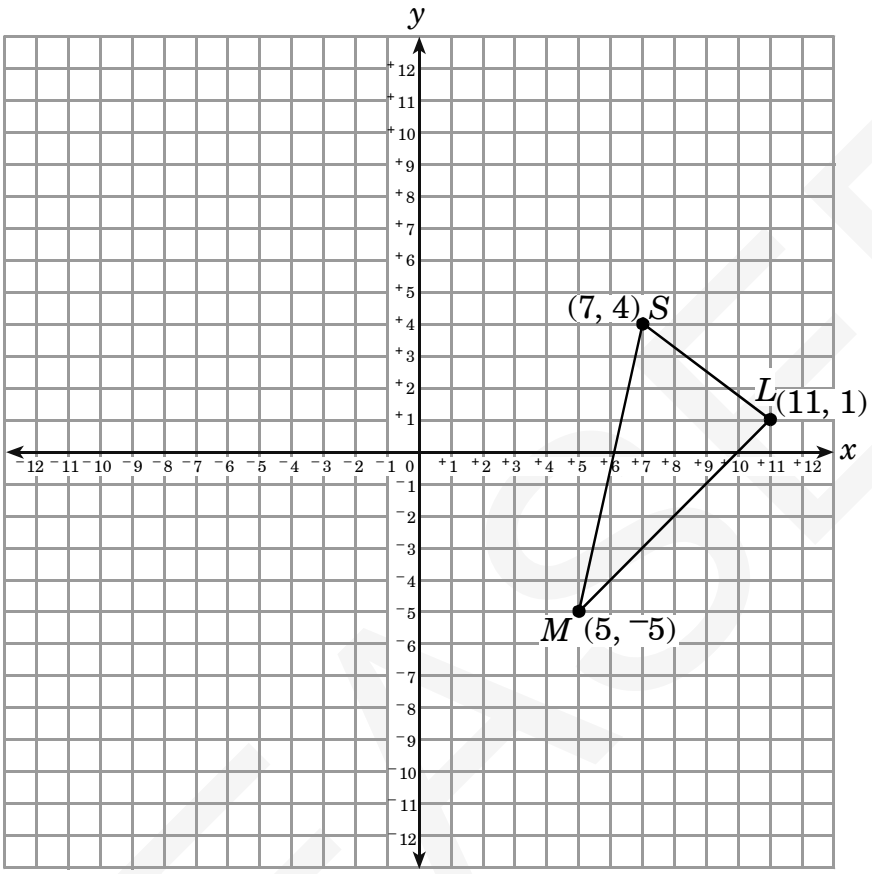

If $\triangle SLM$ is rotated 180° about the origin, what will be the coordinates for the image of M?

A $(5, 5)$

B $(5, {}^{-}5)$

C $({}^{-}5, 5)$

D $({}^{-}5, {}^{-}5)$

RELEASED

20. The vertex matrix for $\triangle JKL$ is $\begin{bmatrix} {}^{-}2 & 2 & 4 \\ 1 & 5 & 3 \end{bmatrix}$. $\triangle JKL$ is translated 2 units right and 3 units up, resulting in $\triangle J'K'L'$. A translation of 4 units left and 1 unit up is applied to $\triangle J'K'L'$, resulting in $\triangle J''K''L''$. Which matrix expression gives the vertex matrix for $\triangle J''K''L''$?

A $\begin{bmatrix} {}^{-}2 & 2 & 4 \\ 1 & 5 & 3 \end{bmatrix} + \begin{bmatrix} 2 & 2 & 2 \\ 3 & 3 & 3 \end{bmatrix}$

B $\begin{bmatrix} {}^{-}2 & 2 & 4 \\ 1 & 5 & 3 \end{bmatrix} + \begin{bmatrix} {}^{-}4 & {}^{-}4 & {}^{-}4 \\ 1 & 1 & 1 \end{bmatrix}$

C $\begin{bmatrix} {}^{-}2 & 2 & 4 \\ 1 & 5 & 3 \end{bmatrix} + \begin{bmatrix} 2 & 2 & 2 \\ 2 & 2 & 2 \end{bmatrix}$

D $\begin{bmatrix} {}^{-}2 & 2 & 4 \\ 1 & 5 & 3 \end{bmatrix} + \begin{bmatrix} {}^{-}2 & {}^{-}2 & {}^{-}2 \\ 4 & 4 & 4 \end{bmatrix}$

RELEASED

21.

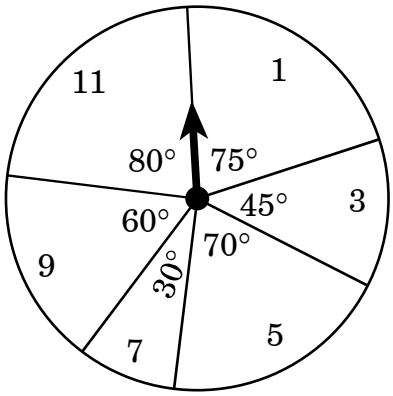

In order to win a game, Sheila must spin a 7 on the spinner below.

If the spinner is fair, what is the probability that she will spin a 7?

A $\frac{1}{12}$

B $\frac{1}{6}$

C $\frac{3}{10}$

D $\frac{5}{12}$

22. Billy is 74 in. tall, and his shadow is 70 in. long. What is the ***approximate*** angle of elevation of the sun?

A 19°

B 43°

C 47°

D 71°

23. The perimeter of a regular hexagon is 48 ft. What is the ***approximate*** area of this polygon?

A 288 ft^2

B 166 ft^2

C 96 ft^2

D 28 ft^2

RELEASED

24.

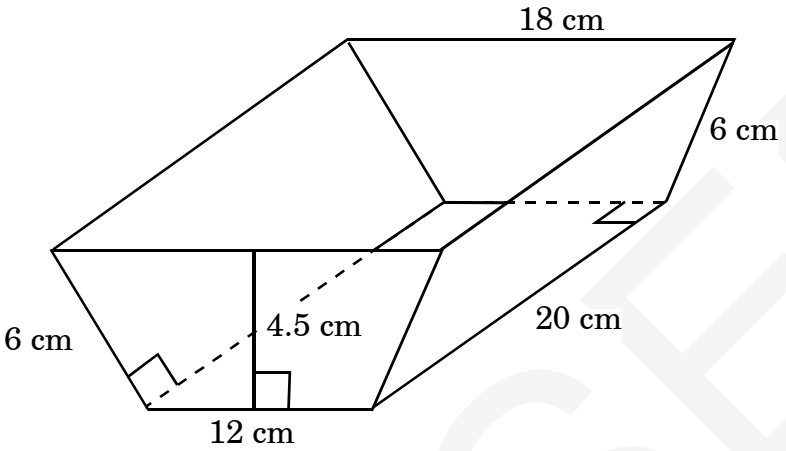

A plastic tray is shown below, with the dimensions labeled. The tray does not have a cover on top. The bottom and two of the sides are rectangles. The remaining two sides are congruent isosceles trapezoids.

What is the total area of the outer surface of the tray?

A 495 cm^2

B 584 cm^2

C 615 cm^2

D 975 cm^2

RELEASED

25. A container in the shape of a rectangular prism has a base that measures 20 centimeters by 30 centimeters and has a height of 15 centimeters. The container is partially filled with water. A student adds more water to the container and notes that the water level rises 2.5 cm. What is the volume of the added water?

A 1,500 cm^3

B 3,600 cm^3

C 4,500 cm^3

D 9,000 cm^3

26.

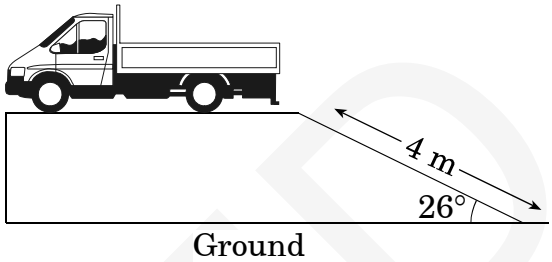

A truck is at the top of a ramp as shown below.

Approximately how high above the ground is the truck?

A 4.45 m

B 3.59 m

C 1.95 m

D 1.75 m

RELEASED

27.

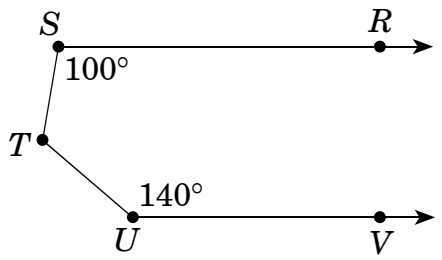

In the figure below, $\overrightarrow{SR} \parallel \overrightarrow{UV}$.

What is $m\angle STU$?

A 60

B 90

C 120

D 240

28.

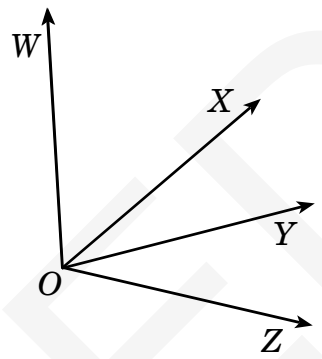

$\overrightarrow{OX}$ is the bisector of $\angle WOZ$ and $\overrightarrow{OY}$ is the bisector of $\angle XOZ$.

If $m\angle YOZ = 26.5$, what is $m\angle WOZ$?

A 53.0

B 79.5

C 106.0

D 132.5

RELEASED

29.

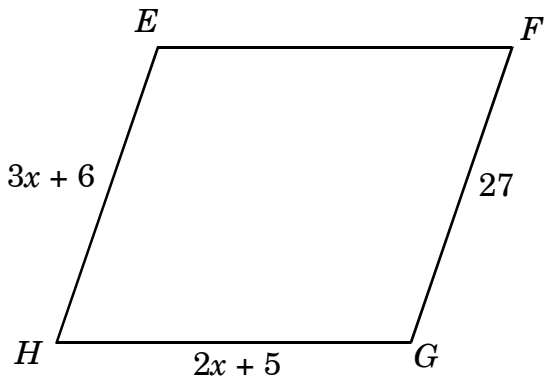

Given parallelogram $EFGH$, what is the length of side $\overline{EF}$?

A 27

B 21

C 19

D 7

30. Given $\angle VYX$ is bisected by $\overrightarrow{YW}$, $m\angle VYX = (6r - 18)$, and $m\angle VYW = 36$. What is the value of r?

A 15

B 30

C 36

D 72

31. Kevin's teacher gave him the following pieces of cardboard.

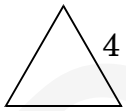

2 equilateral triangles:

4 squares:

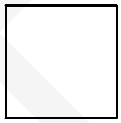

Which polyhedron can Kevin build using some or all of these pieces?

A a triangular prism

B a rectangular prism

C a triangular pyramid

D a square pyramid

RELEASED

32.

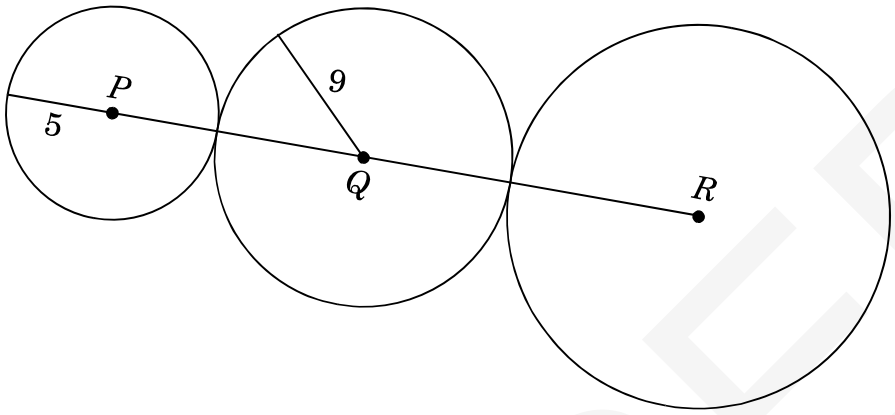

Circles P, Q, and R are shown below. The diameter of circle R is 22.

What is the length of $\overline{PR}$?

A 25

B 34

C 39

D 50

---

33. Based on the coordinates $E(^-2, ^-3)$, $F(3, ^-3)$, $G(6, 1)$, $H(3, 5)$, $I(^-2, 5)$, and $J(1, 1)$, what ***best*** describes polygon $EFGHIJ$?

A equilateral convex

B equilateral concave

C equiangular concave

D equiangular convex

34. What is the inverse of the statement in the box?

If a polygon is regular, then it is convex.

A If a polygon is not regular, then it is not convex.

B If a polygon is convex, then it is regular.

C If a polygon is not regular, then it is convex.

D If a polygon is not convex, then it is not regular.

RELEASED

35.

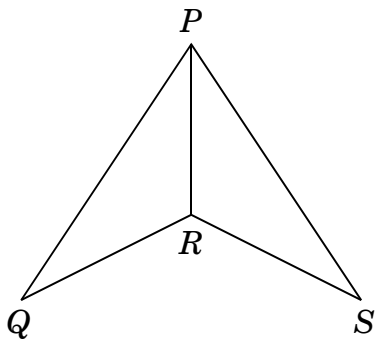

Which parts must be congruent to prove $\triangle PQR \cong \triangle PSR$ by SAS?

A $\angle Q \cong \angle S$ and $\overline{QP} \cong \overline{SP}$

B $\angle Q \cong \angle S$ and $\overline{QR} \cong \overline{SR}$

C $\angle QRP \cong \angle SRP$ and $\overline{QP} \cong \overline{SP}$

D $\angle QPR \cong \angle SPR$ and $\overline{QP} \cong \overline{SP}$

36. A plane intersects a sphere that has a radius of 13 cm. The distance from the center of the sphere to the closest point on the plane is 5 cm. What is the radius of the circle that is the intersection of the sphere and the plane?

A 8 cm

B 10 cm

C 12 cm

D 13 cm

RELEASED

37.

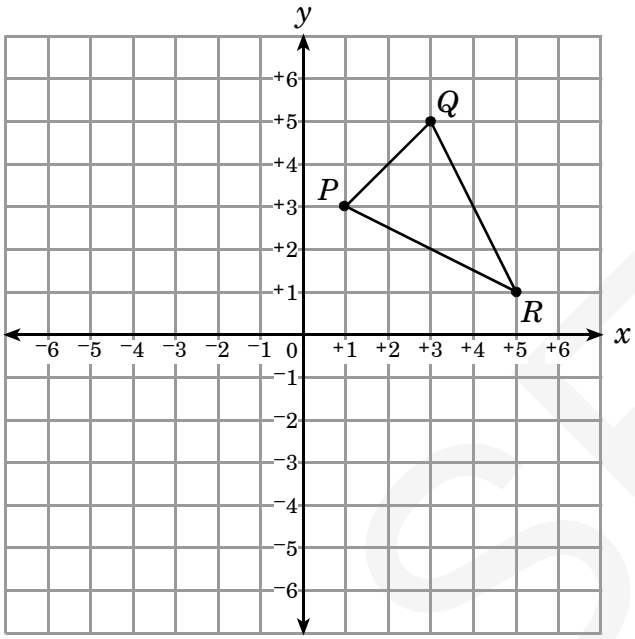

$\triangle PQR$, shown below, will be rotated clockwise 180° about the origin.

Which rule describes the transformation?

A $(x', y') = (x, y)$

B $(x', y') = (-x, y)$

C $(x', y') = (x, -y)$

D $(x', y') = (-x, -y)$

RELEASED

38. The vertex matrix for $\triangle RST$ is $\begin{bmatrix} {}^{-}2 & 3 & 2 \\ {}^{-}3 & {}^{-}1 & {}^{-}4 \end{bmatrix}$. $\triangle R'S'T'$ is the image produced by translating $\triangle RST$ 3 units left and 4 units up. What is the vertex matrix for $\triangle R'S'T'$?

A $\begin{bmatrix} {}^{-}5 & 0 & {}^{-}1 \\ {}^{-}7 & {}^{-}5 & {}^{-}8 \end{bmatrix}$

B $\begin{bmatrix} {}^{-}5 & 0 & {}^{-}1 \\ 1 & 3 & 0 \end{bmatrix}$

C $\begin{bmatrix} 1 & 6 & 5 \\ {}^{-}7 & {}^{-}5 & {}^{-}8 \end{bmatrix}$

D $\begin{bmatrix} 1 & 6 & 5 \\ 1 & 3 & 0 \end{bmatrix}$

39. Triangle PQR has vertices $P({}^{-}1, 3)$, $Q(1, 2)$, and $R({}^{-}2, {}^{-}1)$. When $\triangle PQR$ is reflected over the line $y = {}^{-}2$, what are the coordinates of P'?

A $({}^{-}1, {}^{-}3)$

B $({}^{-}1, {}^{-}7)$

C $({}^{-}2, {}^{-}2)$

D $({}^{-}3, {}^{-}3)$

40. The vertex matrix for $\triangle MNO$ is $\begin{bmatrix} 5 & 0 & 8 \\ {}^{-}3 & 2 & {}^{-}4 \end{bmatrix}$. What is the vertex matrix for $\triangle M'N'O'$, the image produced by reflecting $\triangle MNO$ over the x-axis?

A $\begin{bmatrix} 5 & 0 & 8 \\ {}^{-}3 & 2 & {}^{-}4 \end{bmatrix}$

B $\begin{bmatrix} 5 & 0 & 8 \\ 3 & {}^{-}2 & 4 \end{bmatrix}$

C $\begin{bmatrix} {}^{-}5 & 0 & {}^{-}8 \\ 3 & {}^{-}2 & 4 \end{bmatrix}$

D $\begin{bmatrix} {}^{-}5 & 0 & {}^{-}8 \\ {}^{-}3 & 2 & {}^{-}4 \end{bmatrix}$

RELEASED

41.

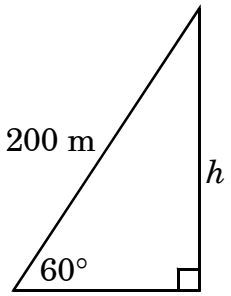

A right triangle is shown below.

What is the ***approximate*** value of h?

A 100 meters

B 115 meters

C 140 meters

D 173 meters

42.

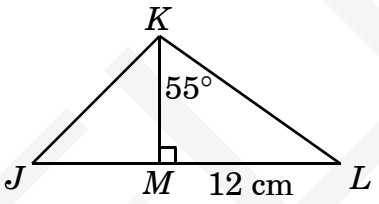

$\overline{KM}$ is an altitude of $\triangle JKL$, and $\overline{KM} \cong \overline{JM}$. The measure of $\angle LKM$ is 55°, and $ML = 12$ cm.

What is the ***approximate*** length of $\overline{JK}$?

A 8.4 cm

B 11.9 cm

C 20.7 cm

D 24.2 cm

43.

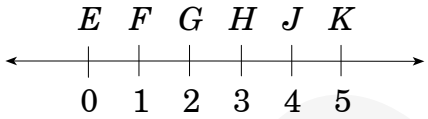

A number line is shown below.

Point P will be picked at random on $\overline{EK}$. What is the probability that P will be on $\overline{FK}$?

A $\frac{4}{6}$

B $\frac{3}{4}$

C $\frac{4}{5}$

D $\frac{5}{6}$

RELEASED

44.

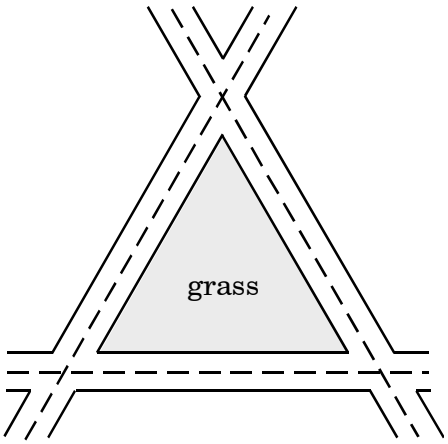

Katie, a gardener, needs to put grass seeds on the triangle formed by the 3 roads below. Each side of the grass triangle is 350 ft long.

If one bag of seed covers 10,000 ft^2, how many bags will Katie need to buy?

A 5

B 6

C 7

D 8

45. What is the ***approximate*** surface area of a right hexagonal prism with a base perimeter of 96 meters and a height of 10 meters? (Use $S = ap + ph$, where a is the apothem of the base, p is the perimeter of the base, and h is the height of the prism.)

A 3,620 m^2

B 2,290 m^2

C 1,728 m^2

D 1,625 m^2

46. The ratio of the height of the pyramid to the edge of the square base is 1.5 to 1. The height of the pyramid is 3 meters. What is the ***approximate*** length of the slant height of the pyramid?

A 4.4 m

B 3.2 m

C 2.8 m

D 1.4 m

RELEASED

47.

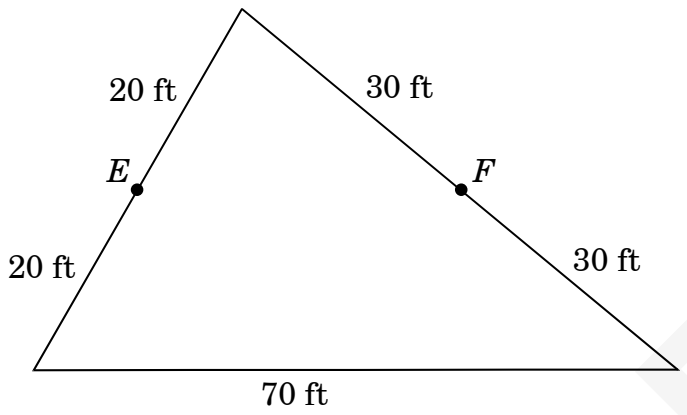

How long is $\overline{EF}$?

A 20 ft

B 25 ft

C 30 ft

D 35 ft

RELEASED

48.

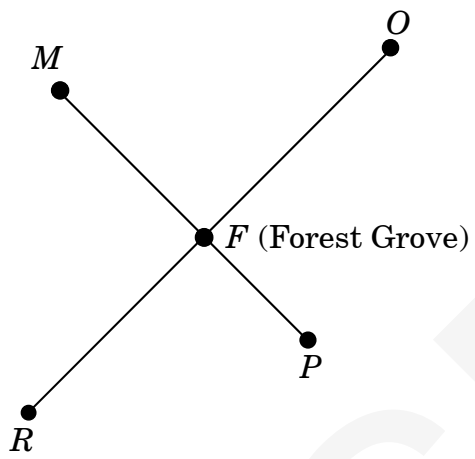

According to the map, the road connecting the cities of Oakton (O) and Ridgeton (R) intersects the road connecting Maple View (M) and Pineville (P).

If the roads intersect in the town of Forest Grove (F) in the diagram, which statement is ***always*** true?

A $MP = RO$

B $\overline{PF} \perp \overline{OF}$

C $\angle OFP \cong \angle RFM$

D $\angle RFP \cong \angle MFR$

RELEASED

49.

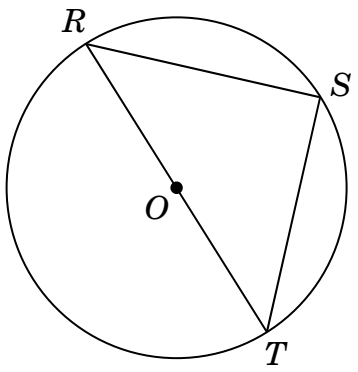

In circle O shown below, $\overline{RS} \cong \overline{ST}$.

What kind of triangle is $\triangle RST$?

A right

B acute

C obtuse

D scalene

50.

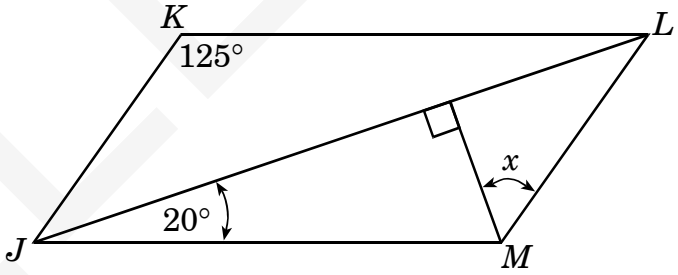

Figure $JKLM$ is a parallelogram.

What is the value of x?

A 65°

B 55°

C 45°

D 35°

RELEASED

51.

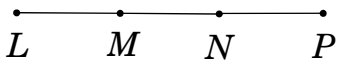

Given $\overline{LP}$, $LM = (3x + 1)$, $MN = (4x - 3)$, $NP = (6x - 5)$, and $\overline{LM} \cong \overline{NP}$.

What is the length of $\overline{MP}$?

A 2

B 7

C 12

D 19

52. What is the measure of an interior angle of a regular hexagon?

A 45°

B 60°

C 120°

D 135°

53.

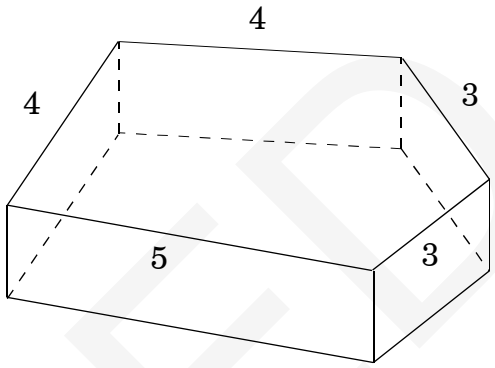

What is the ***best*** description of the solid figure shown below?

A a regular polygon

B a convex polygon

C a regular polyhedron

D a nonregular polyhedron

54. What is the converse of the statement in the box?

If today is Saturday, then there is no school today.

A If there is no school today, then today is Saturday.

B If there is school today, then today is not Saturday.

C If today is not Saturday, then there is school today.

D If today is not Saturday, then there is no school today.

RELEASED

55.

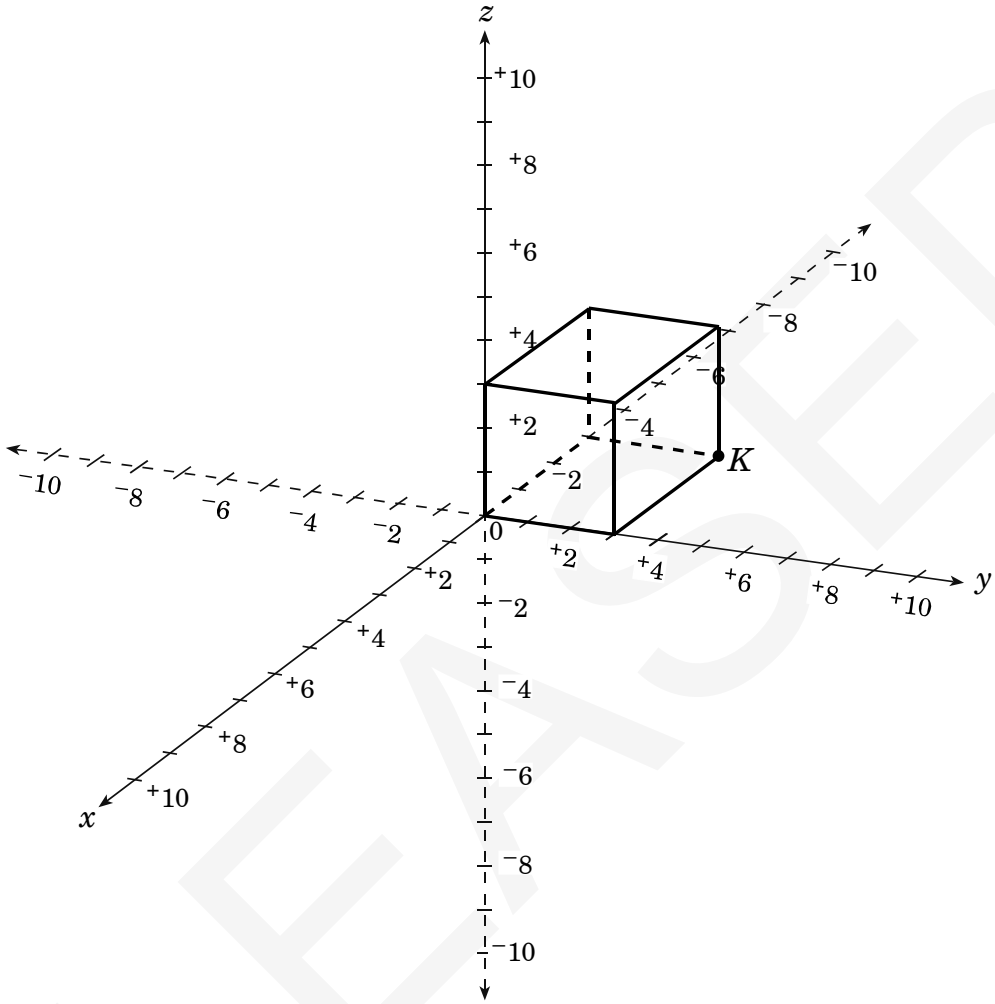

What are the coordinates of vertex K for the cube shown below?

A $(^{-}3, 3, 0)$

B $(^{-}3, 0, 3)$

C $(0, 3, ^{-}3)$

D $(3, ^{-}3, 0)$

RELEASED

56.

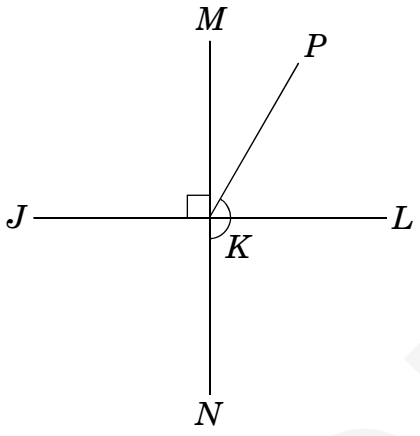

In the diagram below, $\overline{MN} \perp \overline{JL}$.

Which statement must be true?

A $m\angle PKN = m\angle JKP$

B $m\angle PKN = 90 + m\angle JKP$

C $m\angle PKN = 180 - m\angle JKP$

D $m\angle PKN = 270 - m\angle JKP$

RELEASED

57.

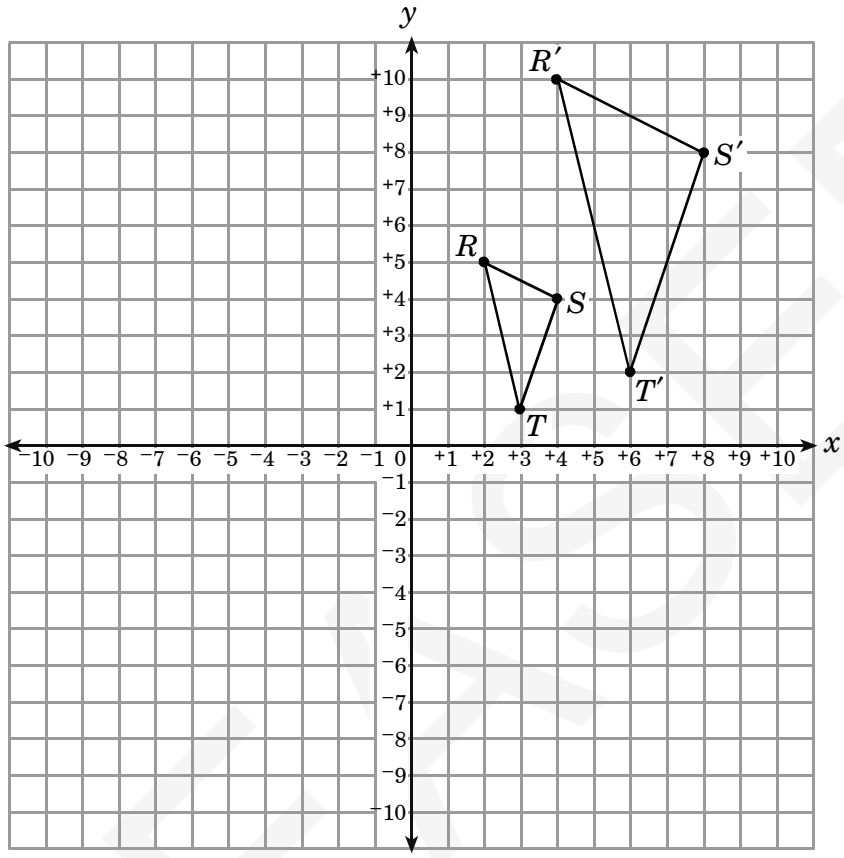

In the diagram below, $\triangle R'S'T'$ is the image produced by applying a transformation to $\triangle RST$.

Which matrix calculation will give the vertex matrix for $\triangle R'S'T'$?

A $2\begin{bmatrix} 2 & 4 & 3 \\ 5 & 4 & 1 \end{bmatrix}$

B $\frac{1}{2}\begin{bmatrix} 4 & 8 & 6 \\ 10 & 8 & 2 \end{bmatrix}$

C $\begin{bmatrix} 2 & 2 & 2 \\ 2 & 2 & 2 \end{bmatrix} + \begin{bmatrix} 2 & 4 & 3 \\ 5 & 4 & 1 \end{bmatrix}$

D $\begin{bmatrix} \frac{1}{2} & \frac{1}{2} & \frac{1}{2} \\ \frac{1}{2} & \frac{1}{2} & \frac{1}{2} \end{bmatrix} + \begin{bmatrix} 4 & 8 & 6 \\ 10 & 8 & 2 \end{bmatrix}$

RELEASED

58. $\triangle NOP$ has vertices $N(2, 3)$, $O(^{-}1, 4)$, and $P(3, ^{-}5)$. Which matrix calculation is used to determine the vertex matrix for the image $\triangle N'O'P'$ produced by a reflection across the y-axis?

A $\begin{bmatrix} ^{-}1 & 0 \\ 0 & 1 \end{bmatrix}\begin{bmatrix} 2 & ^{-}1 & 3 \\ 3 & 4 & ^{-}5 \end{bmatrix}$

B $\begin{bmatrix} 1 & 0 \\ 0 & ^{-}1 \end{bmatrix}\begin{bmatrix} 2 & ^{-}1 & 3 \\ 3 & 4 & ^{-}5 \end{bmatrix}$

C $\begin{bmatrix} ^{-}1 & 0 \\ 0 & ^{-}1 \end{bmatrix}\begin{bmatrix} 2 & ^{-}1 & 3 \\ 3 & 4 & ^{-}5 \end{bmatrix}$

D $\begin{bmatrix} 0 & 1 \\ 1 & 0 \end{bmatrix}\begin{bmatrix} 2 & ^{-}1 & 3 \\ 3 & 4 & ^{-}5 \end{bmatrix}$

RELEASED

59.

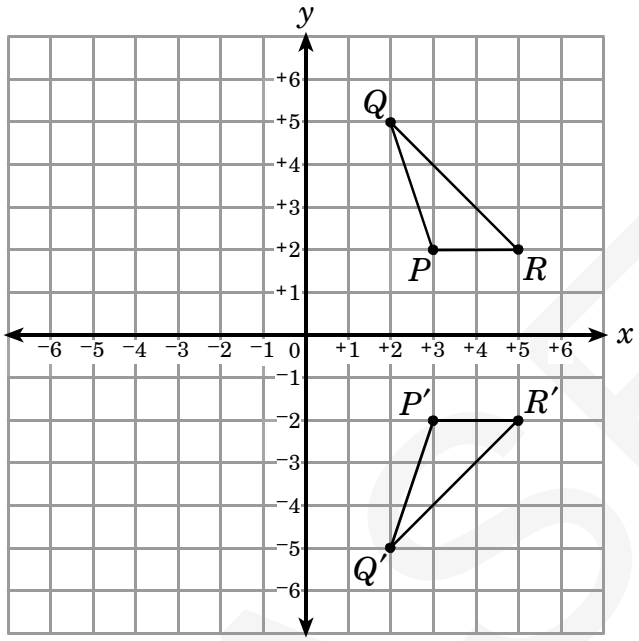

In the graph below, $\triangle P'Q'R'$ is the image produced by applying a transformation to $\triangle PQR$.

Which rule describes the transformation?

A $(x', y') = (x, y)$

B $(x', y') = (-x, -y)$

C $(x', y') = (-x, y)$

D $(x', y') = (x, -y)$

RELEASED

60. Point P' is the image of point P after a counterclockwise rotation of 90° about the origin. If the coordinates of point P' are $(^{-}7, 3)$, what are the coordinates of point P?

A $(^{-}3, ^{-}7)$

B $(^{-}3, 7)$

C $(3, ^{-}7)$

D $(3, 7)$

STOP

End of Geometry Test

RELEASED

North Carolina Test of Geometry
Form H RELEASED Fall 2009
Answer Key

Item Number	Correct Answer	Goal
1	C	1 — Number and Operations
2	D	1 — Number and Operations
3	B	1 — Number and Operations
4	A	1 — Number and Operations
5	D	1 — Number and Operations
6	D	1 — Number and Operations
7	C	2 — Geometry
8	D	2 — Geometry
9	B	2 — Geometry
10	C	2 — Geometry
11	C	2 — Geometry
12	C	2 — Geometry
13	A	2 — Geometry
14	A	2 — Geometry
15	D	2 — Geometry
16	D	2 — Geometry
17	B	3 — Algebra
18	B	3 — Algebra
19	C	3 — Algebra
20	D	3 — Algebra
21	A	1 — Number and Operations
22	C	1 — Number and Operations
23	B	1 — Number and Operations
24	C	1 — Number and Operations
25	A	1 — Number and Operations
26	D	1 — Number and Operations
27	C	2 — Geometry
28	C	2 — Geometry
29	C	2 — Geometry
30	A	2 — Geometry
31	A	2 — Geometry
32	B	2 — Geometry
33	B	2 — Geometry
34	A	2 — Geometry
35	D	2 — Geometry
36	C	2 — Geometry
37	D	3 — Algebra
38	B	3 — Algebra
39	B	3 — Algebra
40	B	3 — Algebra
41	D	1 — Number and Operations
42	B	1 — Number and Operations

RELEASED

43	C	1 — Number and Operations
44	B	1 — Number and Operations
45	B	1 — Number and Operations
46	B	1 — Number and Operations
47	D	2 — Geometry
48	C	2 — Geometry
49	A	2 — Geometry
50	B	2 — Geometry
51	C	2 — Geometry
52	C	2 — Geometry
53	D	2 — Geometry
54	A	2 — Geometry
55	A	2 — Geometry
56	D	2 — Geometry
57	A	3 — Algebra
58	A	3 — Algebra
59	D	3 — Algebra
60	D	3 — Algebra

RELEASED